6.4-6.5 Study Guide Name:_____hr:_____

Turn to pg. 284 in your textbook. Answer all the questions. For the questions that involve a coordinate plane, you may show your work on this page. All other questions should be done in your spiral.

9-12.

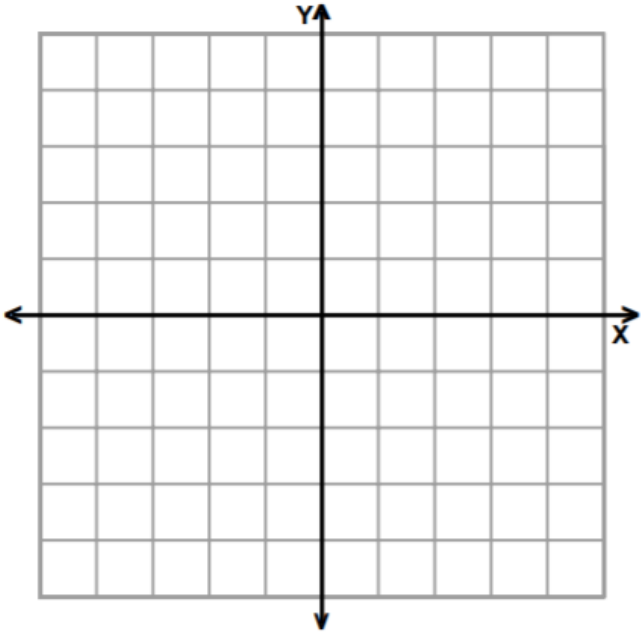

Plot and label the points in the graph below.
Describe the location of the point (quadrant) in your spiral

13.

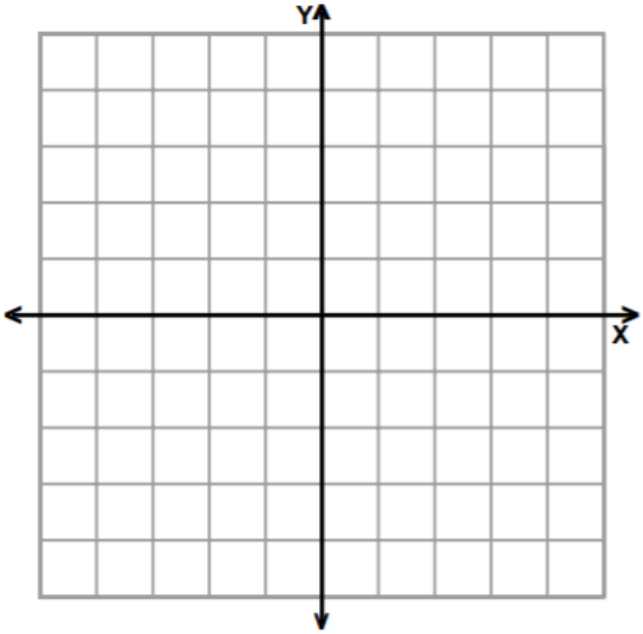

Put a star by your original point

14.

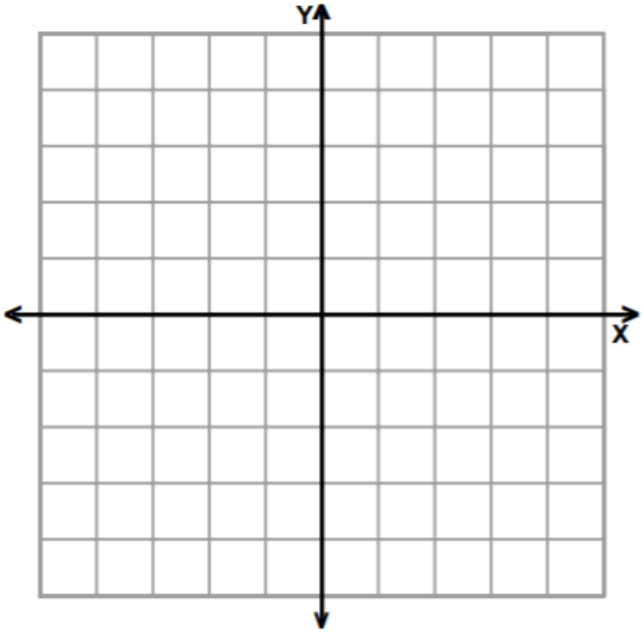

Put a star by your original point

15.

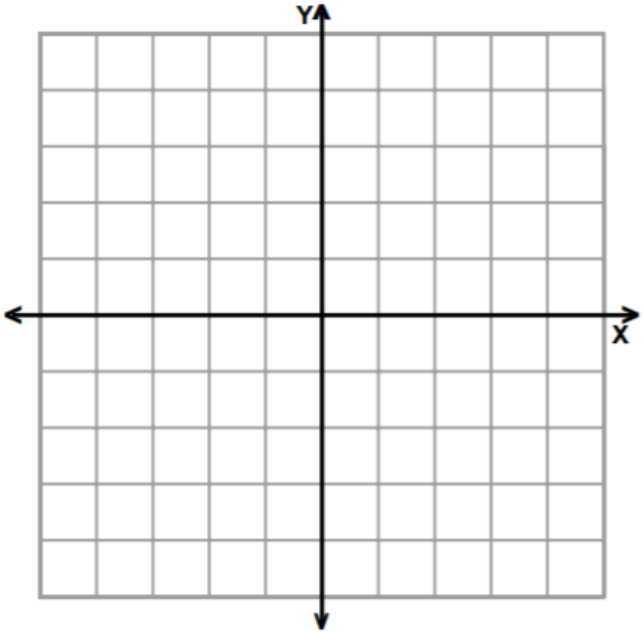

Put a star by your original point

16.

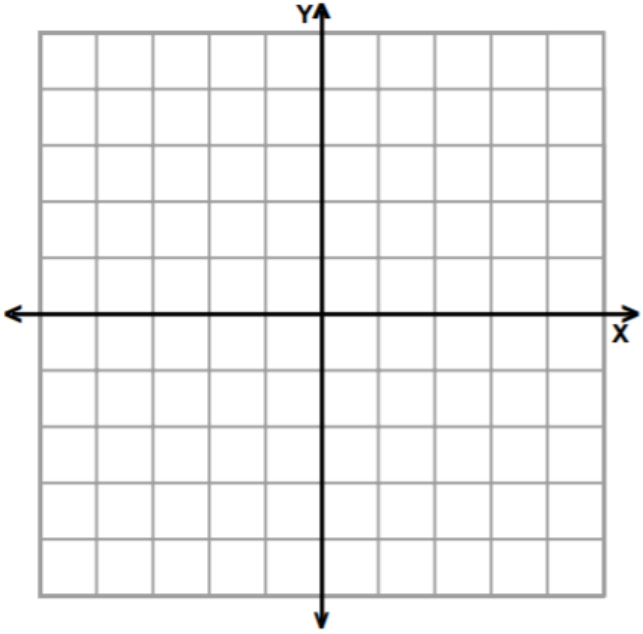

Put a star by your original point

18.

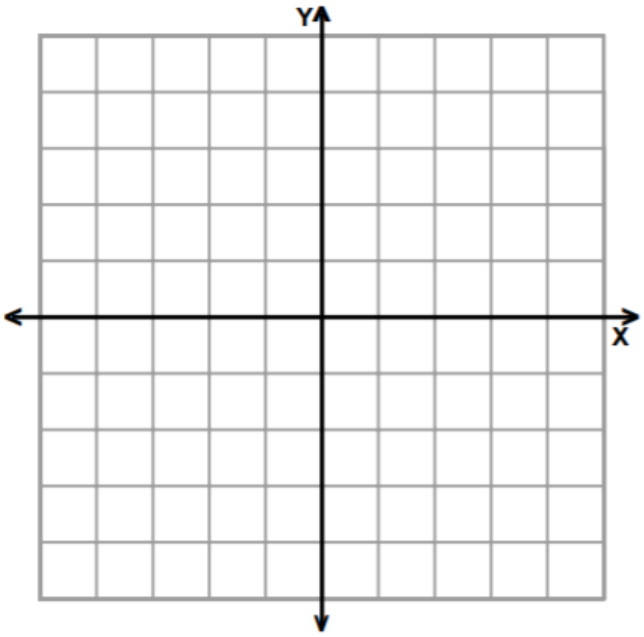

18b_____

18c_____

Define the following vocab words from 6.4-6.5

Positive numbers –

Negative numbers-

Opposites-

Integers-

Absolute Value-

Coordinate Plane-

Origin-

Quadrants-